Ficha 19

Nome: _____ Data: _____

1.

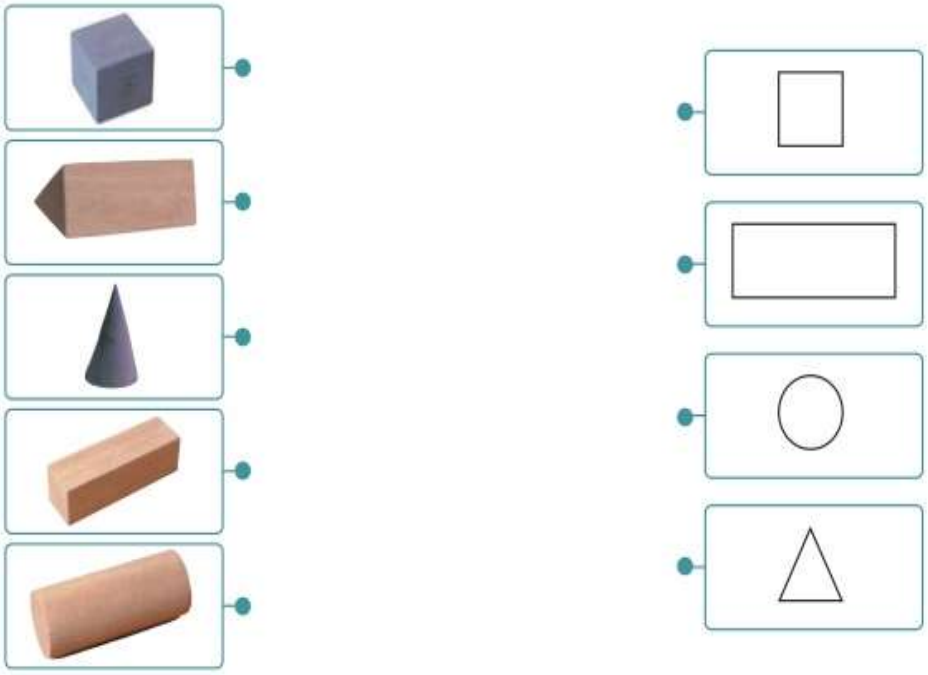

Liga cada sólido às superfícies que nele se encontram.

2. Assinala na tabela as superfícies de cada sólido geométrico.

□						
○						
▭						
△						

3.

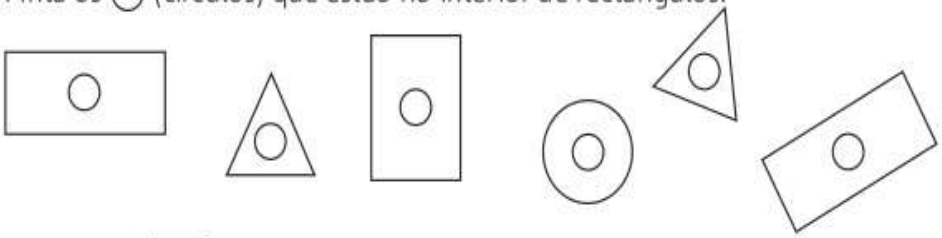

Pinta os ○ (círculos) que estão no interior de rectângulos.

- Quantos ▭ (rectângulos) encontraste?